Homework 8-8 Geometric More Constructions Name_____Period____Score_____

1. WITHOUT USING YOUR NOTES- Describe the steps to make a Perpendicular Bisector of a line.

Find the midpoint of the given line segments. Clearly mark it with a dot and a letter.

2.

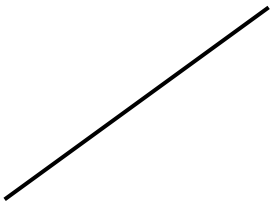

3.

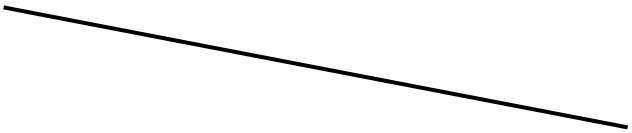

4.

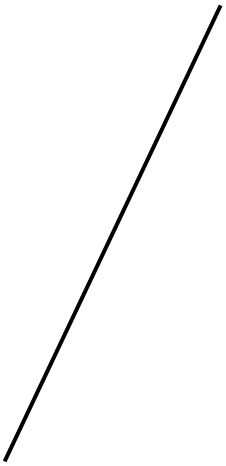

5.

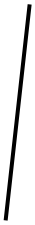

Bisect the given angles

6.

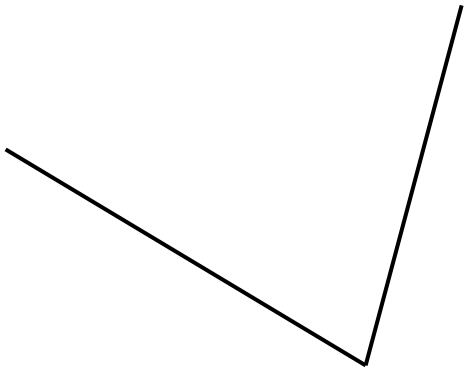

7.

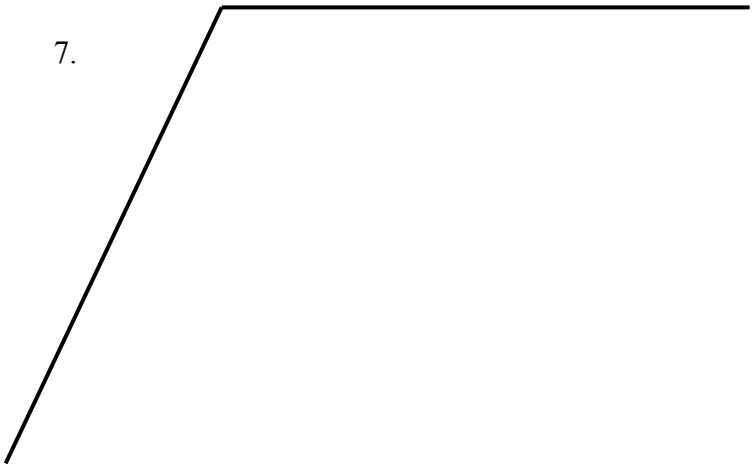

Construct a perpendicular line to the given line passing through the specified point.

8.

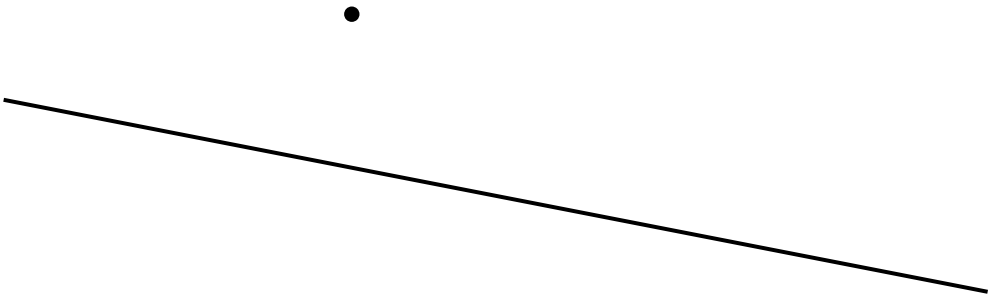

9.

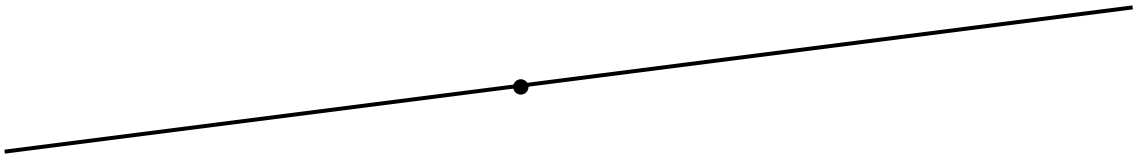

10.

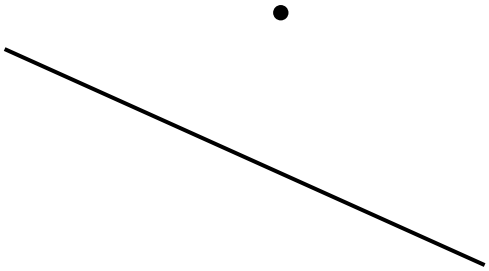

Draw an Equilateral Triangle inside the given circles

11.

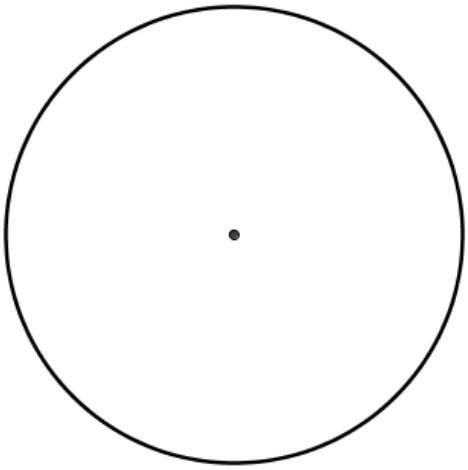

12.

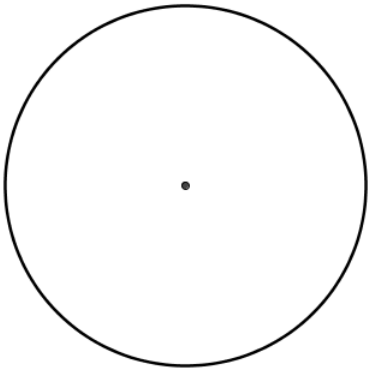

Draw a Square inside the given circles

13.

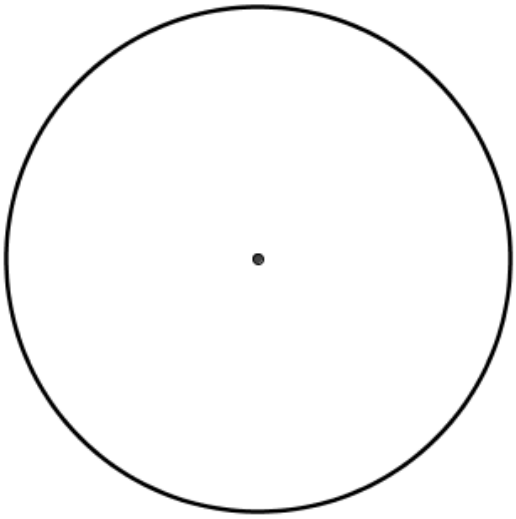

14.

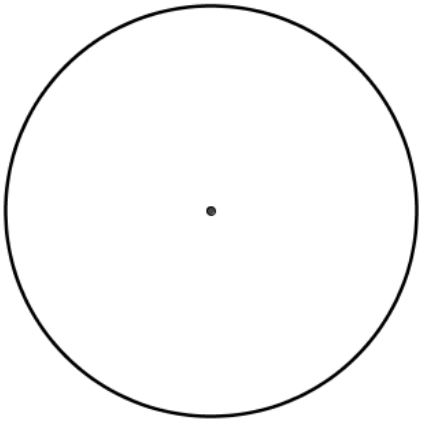

Draw a Regular Hexagon inside the given circles

15.

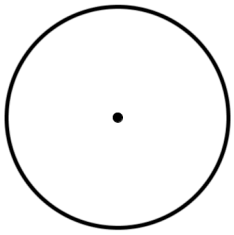

16.

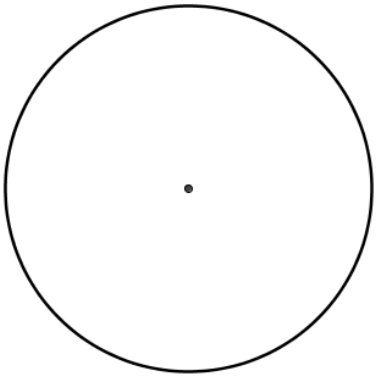

Help on constructions - http://www.mathsisfun.com/geometry/constructions.html