Name:_____ Period:_____

Score:

_____/_____

HW 7-4: Angles in a Quadrilateral

Use the information in the diagram to find $m\angle A$.

1.

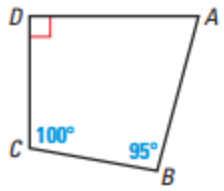

2.

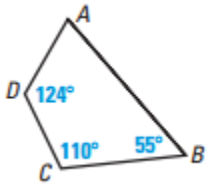

3.

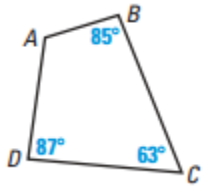

Solve for the value of *x*.

4.

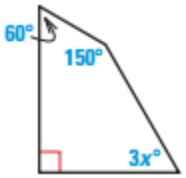

5.

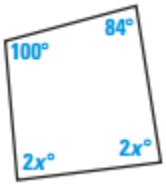

6.

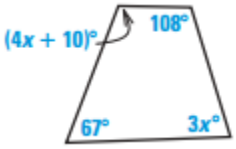

Find the value of the missing angles below. Name the angles you used and their relationship.

7.

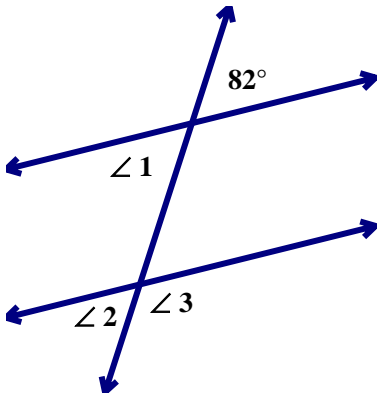

8.

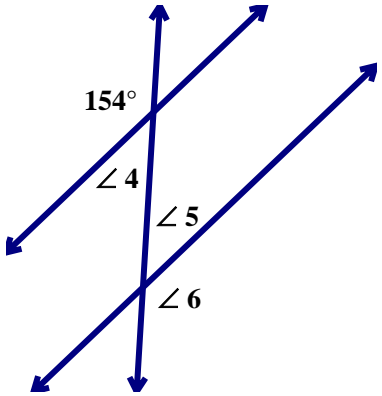